# Calculate the Perimeter of Composite Rectilinear Shapes

I can calculate the perimeter of simple composite rectilinear shapes.

Add the length of each side to find the perimeter of each shape. Not to Scale.

**1.**

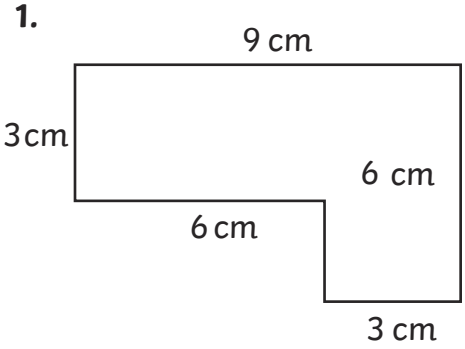


**2.**

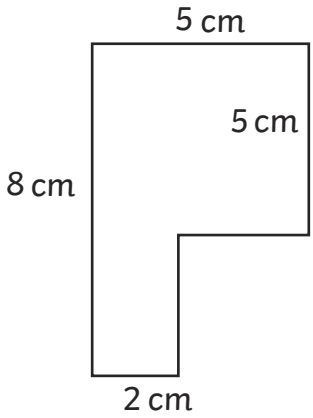


**3.**

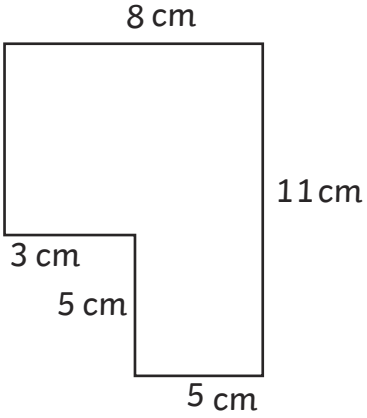


**4.**

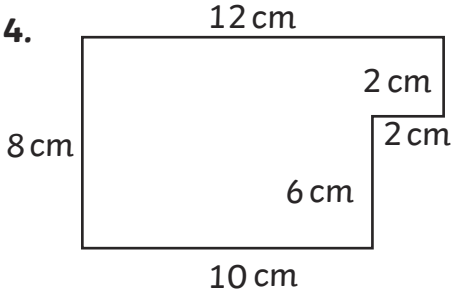


**5.**

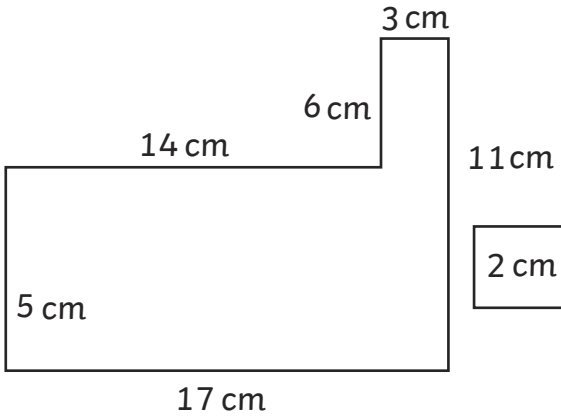


**6.**

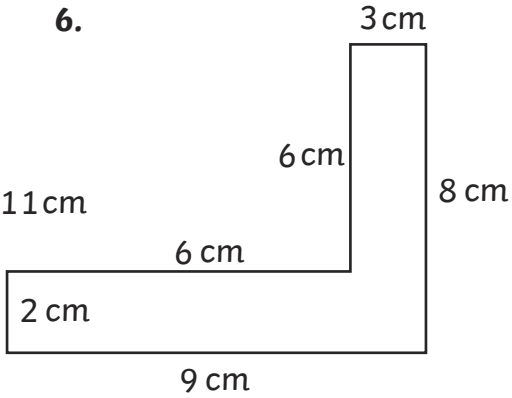


**7.**

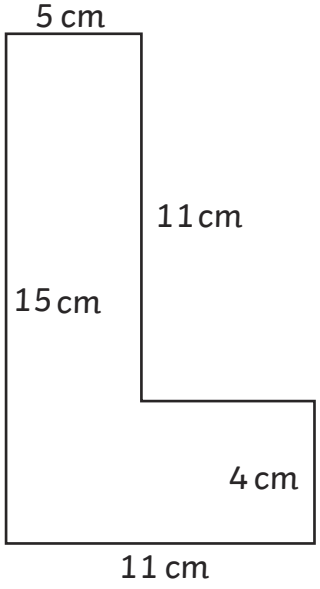


**8.**

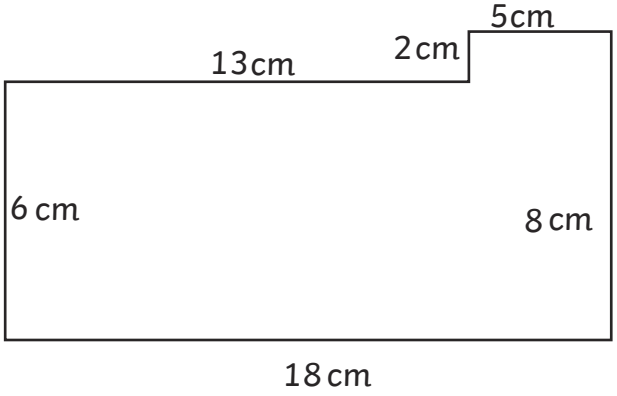


**9.**

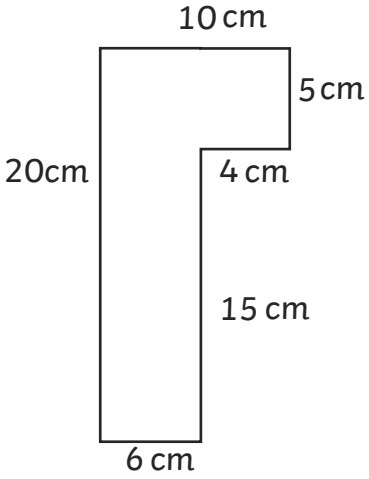

# Calculate the Perimeter of Composite Rectilinear Shapes

Use this grid to draw four composite rectilinear shapes, not to scale, with a perimeter of 40cm.

Use this grid to draw four composite rectilinear shapes, not to scale, with a perimeter of 60cm.

# Calculate the Perimeter of Composite Rectilinear Shapes

I can calculate the perimeter of simple composite rectilinear shapes.

Add the length of each side to find the perimeter of each shape. Not to Scale.

**1.**

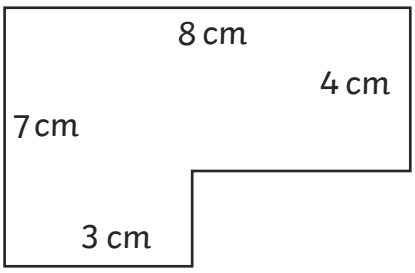


**2.**

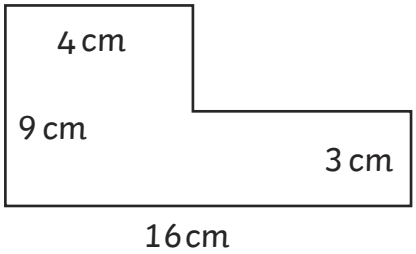


**3.**

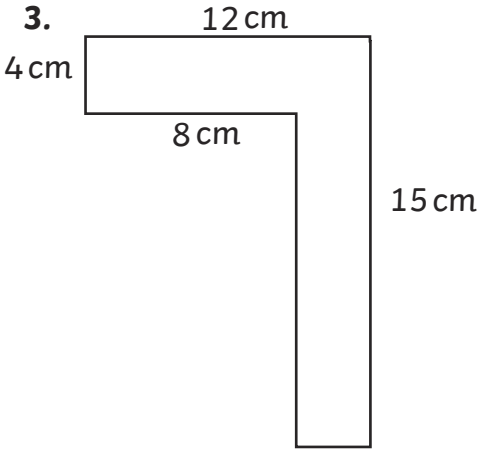


**4.**

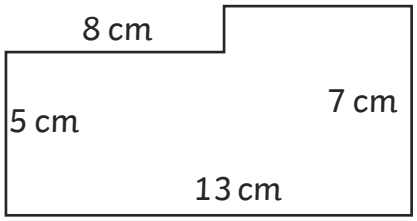


**5.**

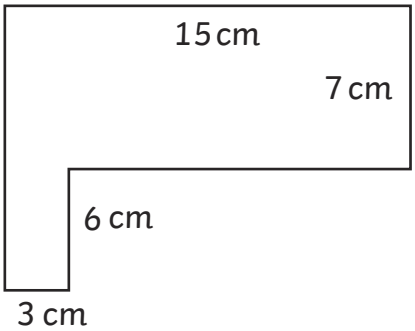


**6.**

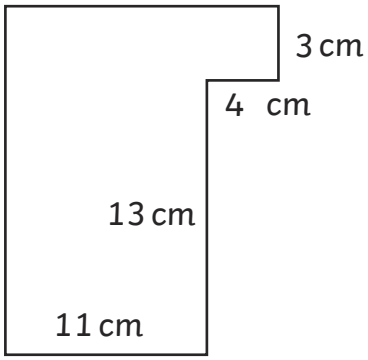


**7.**

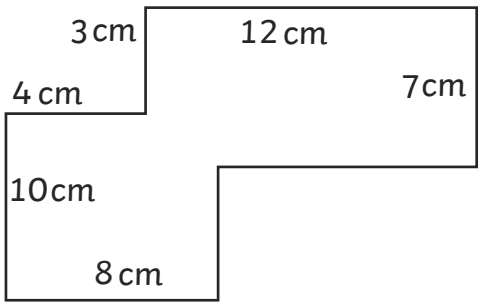


**8.**

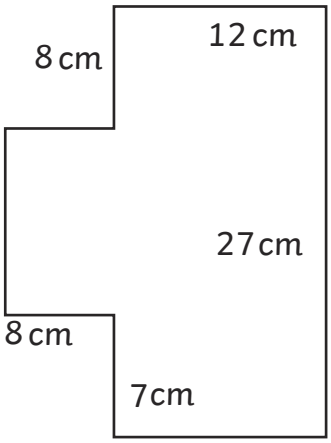


**9.**

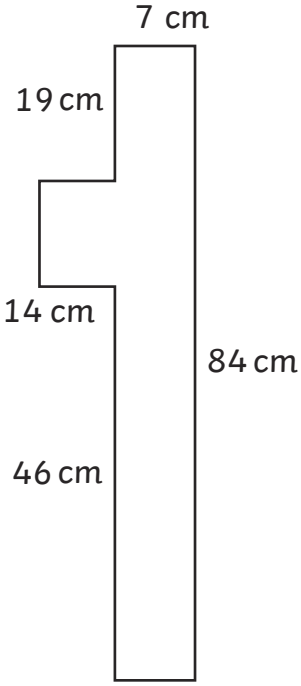

# Calculate the Perimeter of Composite Rectilinear Shapes

Draw four composite rectilinear shapes, not to scale, with a perimeter of 46cm.

Draw four composite rectilinear shapes, not to scale, with a perimeter of 72cm.

# Calculate the Perimeter of Composite Rectilinear Shapes

I can measure the perimeter of simple composite rectilinear shapes.

Measure the length of each side of the shapes and add to find the perimeter.

**1.**

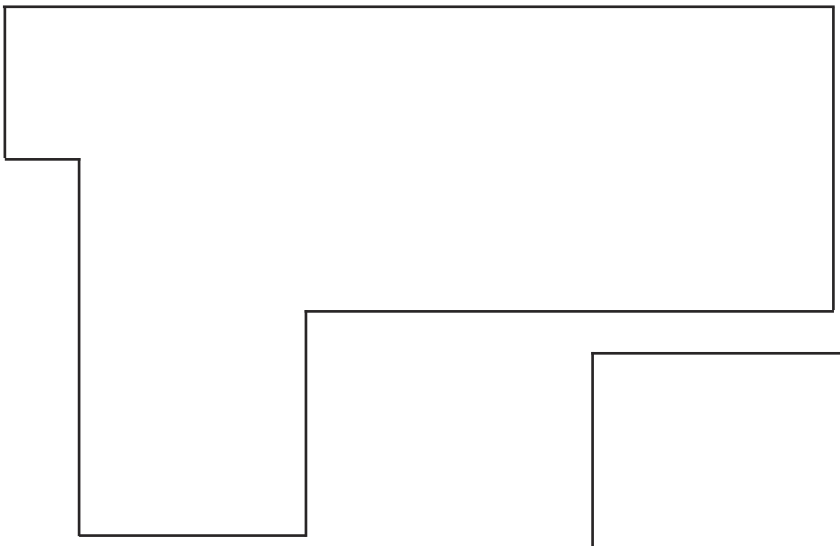

**2.**

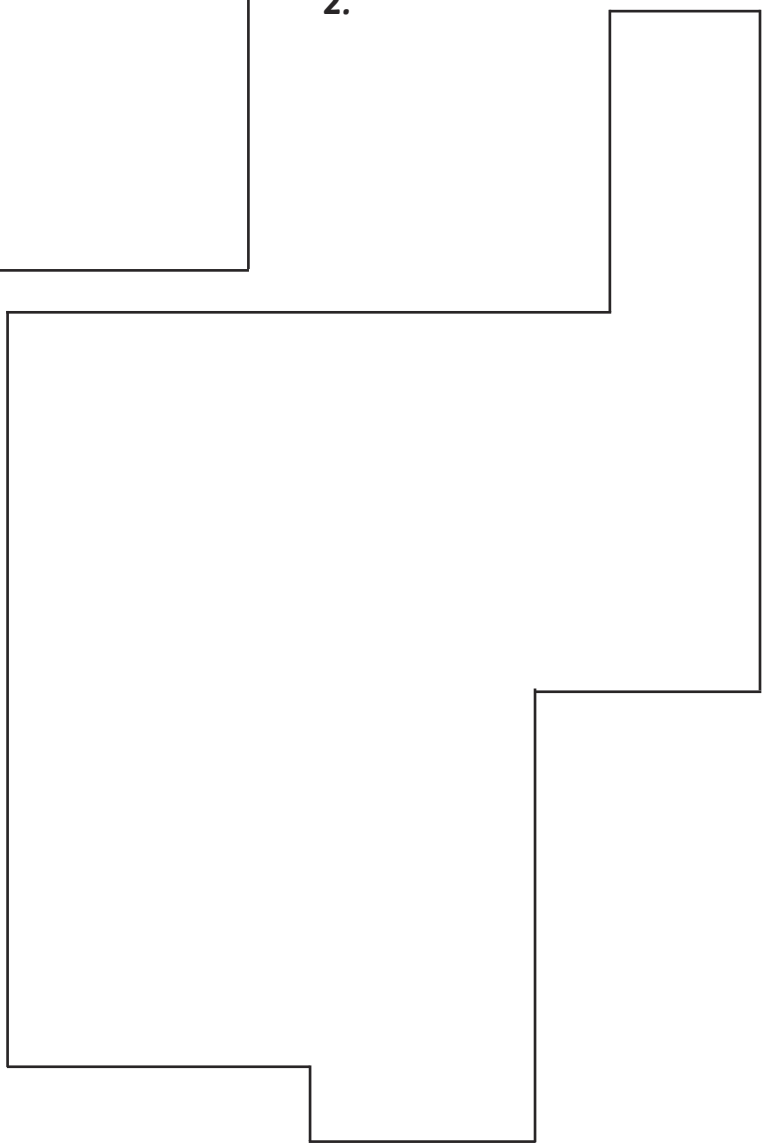

# Calculate the Perimeter of Composite Rectilinear Shapes

3.

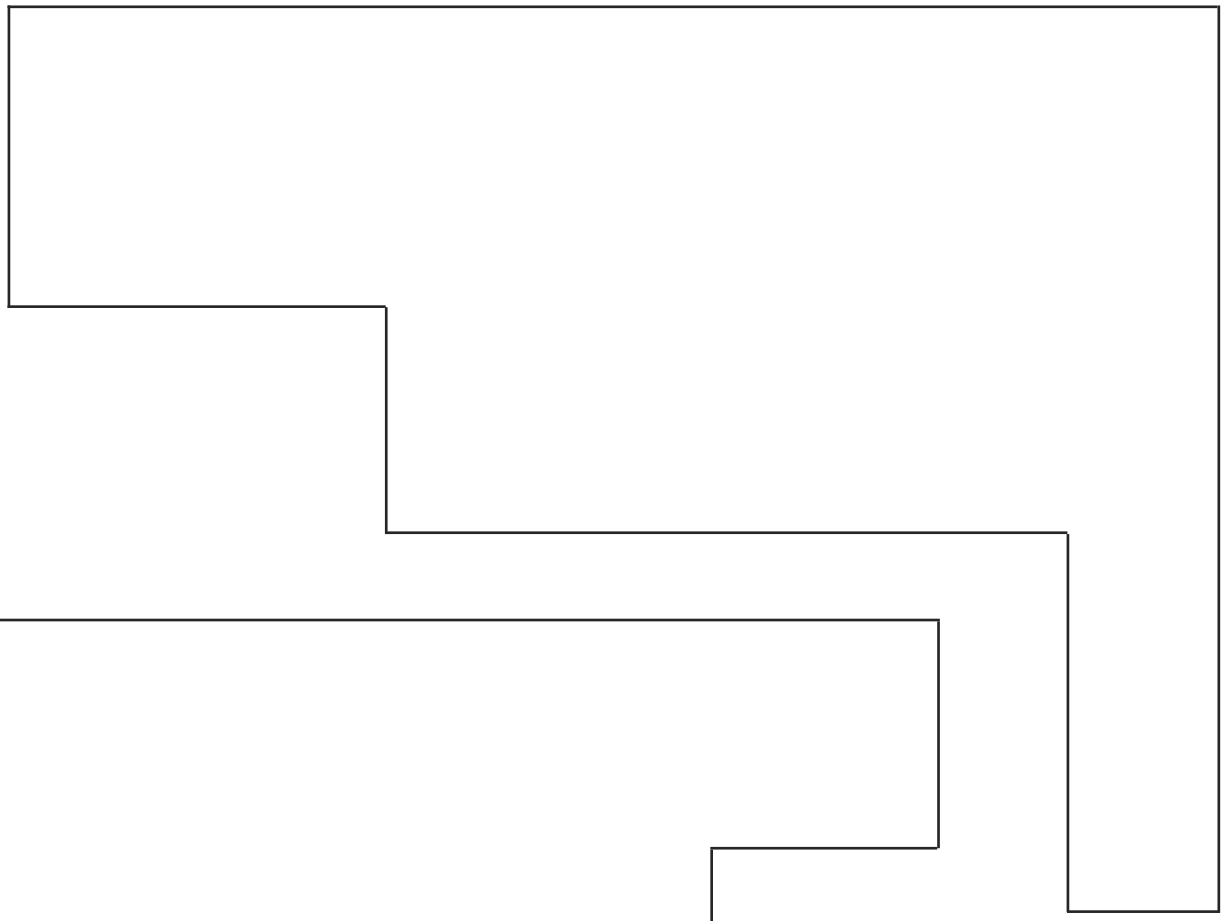

4.

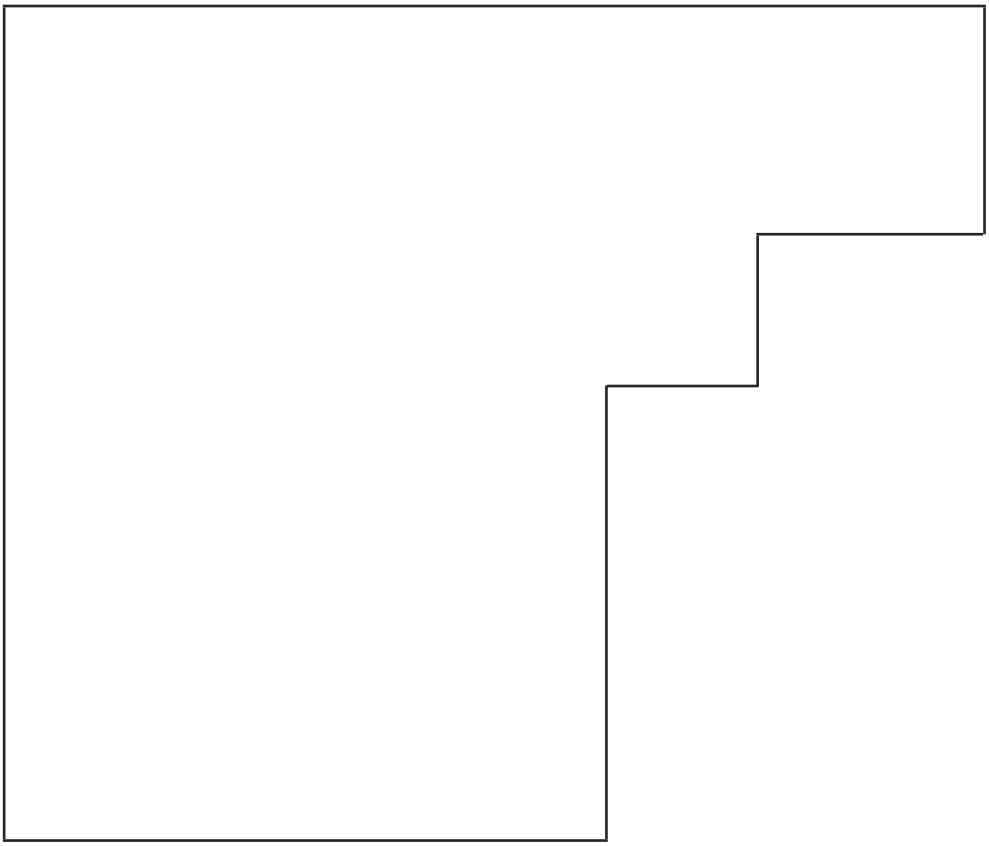

# Calculate the Perimeter of Composite Rectilinear Shapes

5.

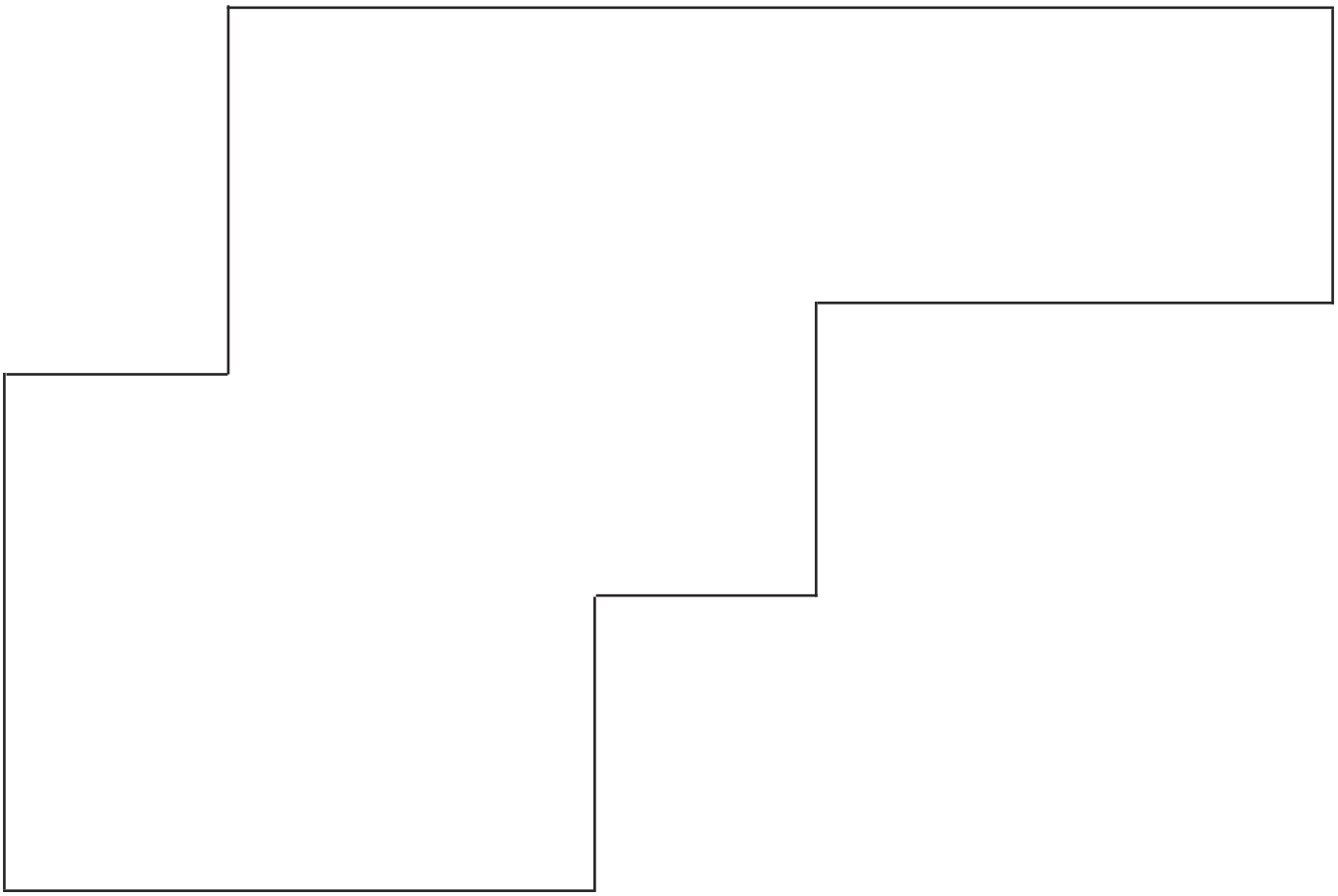

# Calculate the Perimeter of Composite Rectilinear Shapes **Answers**

★

1. 30cm
2. 26cm
3. 38cm
4. 40cm
5. 56cm
6. 34cm
7. 52cm
8. 52cm
9. 60cm

Page 2 answers will vary

★★

1. 30cm
2. 50cm
3. 54cm
4. 40cm
5. 56cm
6. 62cm
7. 58cm
8. 94cm
9. 210cm

Page 2 answers will vary

★★★

1. 36cm
2. 46cm
3. 56cm
4. 48cm
5. 60cm